Geometry **Name_____**
10-3 worksheet

<u>Directions</u>: Find the Area of each regular polygon. Use your notes! A triangle cut-out has been provided for each polygon to help make your drawings more clear. SHOW WORK!

REGULAR OCTAGON, with 20 unit sides

1.)

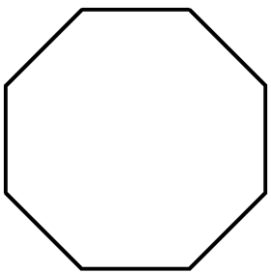

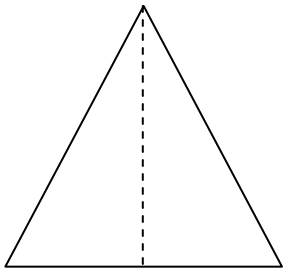

20

REGULAR HEXAGON, with 26 unit sides

2.)

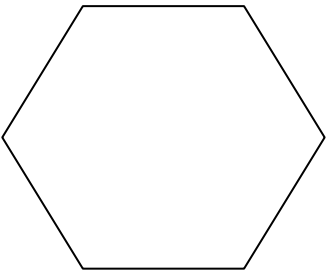

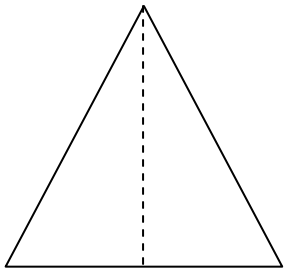

26

REGULAR PENTAGON, with 32 unit sides

3.)

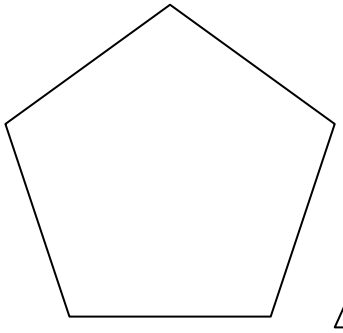

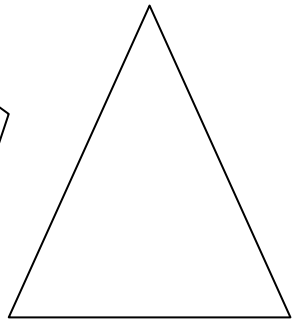

32

REGULAR HEPTAGON, with 14 unit sides

4.)

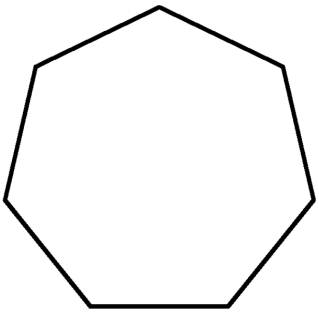

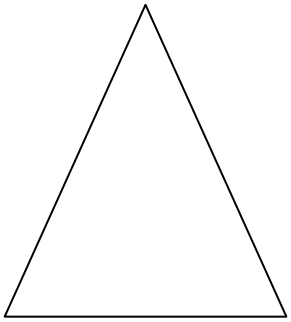

14